Verschiedene Darstellungen in Punktebilder übertragen

❶ Zeichne zu jedem Bild ein Punktebild.
Schreibe die Plusaufgabe und die Malaufgabe dazu.

a)

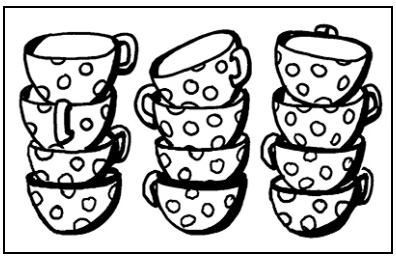

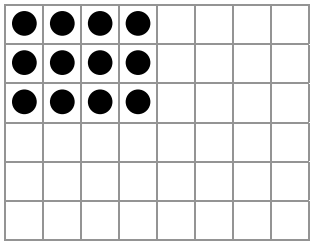

4 + 4 + 4 = 12

b)

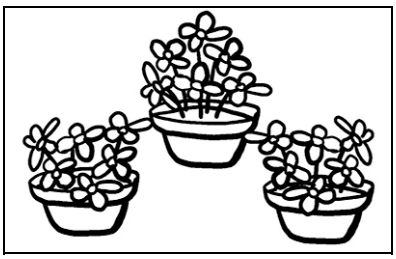

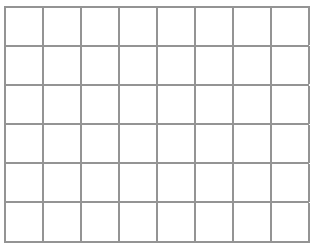

c)

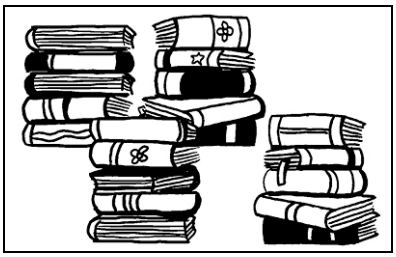

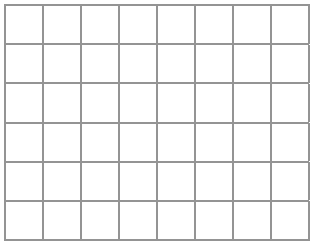

d)

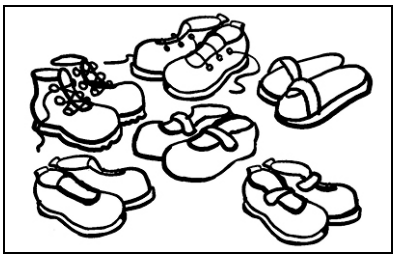

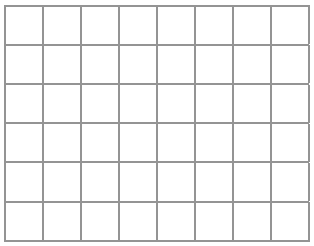

e)

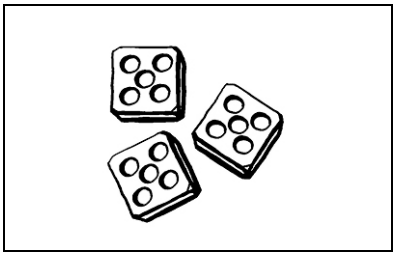

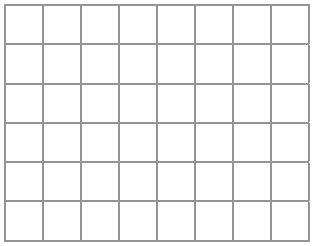

f)

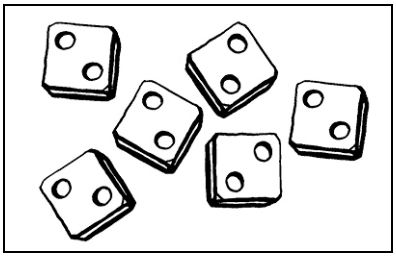

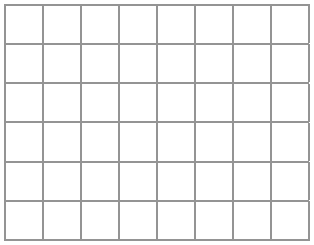

© 2014 Cornelsen Schulverlage GmbH, Berlin.
Alle Rechte vorbehalten.